Write your name here

Surname	Other names

In the style of:

Edexcel GCSE

Centre Number | Candidate Number

Mathematics A

Probability Tree

Higher Tier

Past Paper Style Questions
Arranged by Topic

Paper Reference
1MA0/1H

You must have: Ruler graduated in centimetres and millimetres, protractor, pair of compasses, pen, HB pencil, eraser. Tracing paper may be used.

Total Marks

Instructions

- Use **black** ink or ball-point pen.
- **Fill in the boxes** at the top of this page with your name, centre number and candidate number.
- Answer **all** questions.
- Answer the questions in the spaces provided – *there may be more space than you need.*
- **Calculators must not be used.**

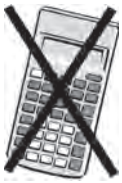

Information

- The total mark for this paper is 100
- The marks for **each** question are shown in brackets – *use this as a guide as to how much time to spend on each question.*
- Questions labelled with an **asterisk** (*) are ones where the quality of your written communication will be assessed.

Advice

- Read each question carefully before you start to answer it.
- Keep an eye on the time.
- Try to answer every question.
- Check your answers if you have time at the end.

Turn over ▶

Lots more free papers at www.bland.in

1. David goes to a club.
He has one go at Darts. He has one go at Pool.

The probability that he wins at Darts is 0.3
The probability that he wins at Pool is 0.4

(a)

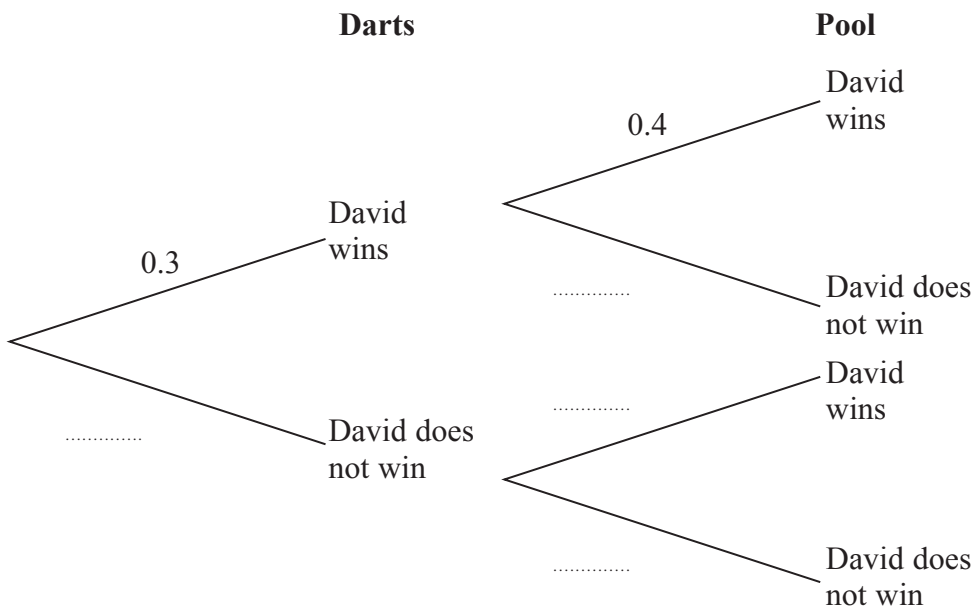

Complete the probability tree diagram.

(2)

(b) Work out the probability that David wins at Darts and also wins at Pool.

(2)

Total for Question 1 is 4 marks)

Lots more free papers at www.bland.in

2.

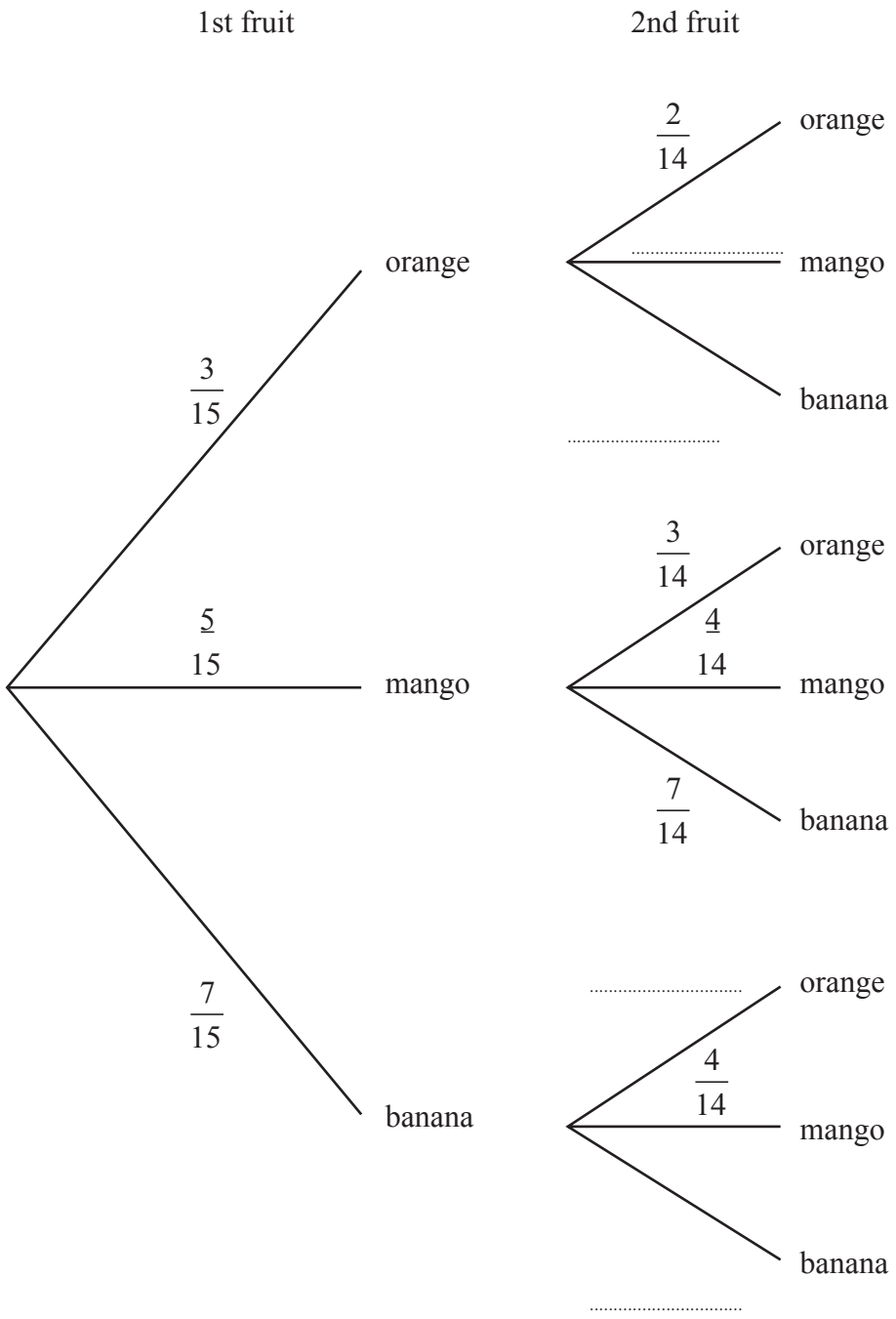

A bowl contains 3 oranges, 5 mangoes and 7 bananas.

One fruit is taken, at random, from the bowl and **not** replaced. Another fruit is then taken, at random, from the bowl.

A tree diagram representing these two events is shown below.

(a) Complete the tree diagram representing these two events.

(2)

(b) Find the probability that both fruit are bananas. Give your answer as a simplified fraction.

(2)

Lots more free papers at www.bland.in

(Total 4 marks)

3. Tara has 8 balls in a box.
5 of the balls are blue.
3 of the balls are red.

Tara takes at random a ball from the box and writes down its colour.
Tara puts the ball back in the box.

Then Tara takes at random a second ball from the box, and writes down its colour.

(a)

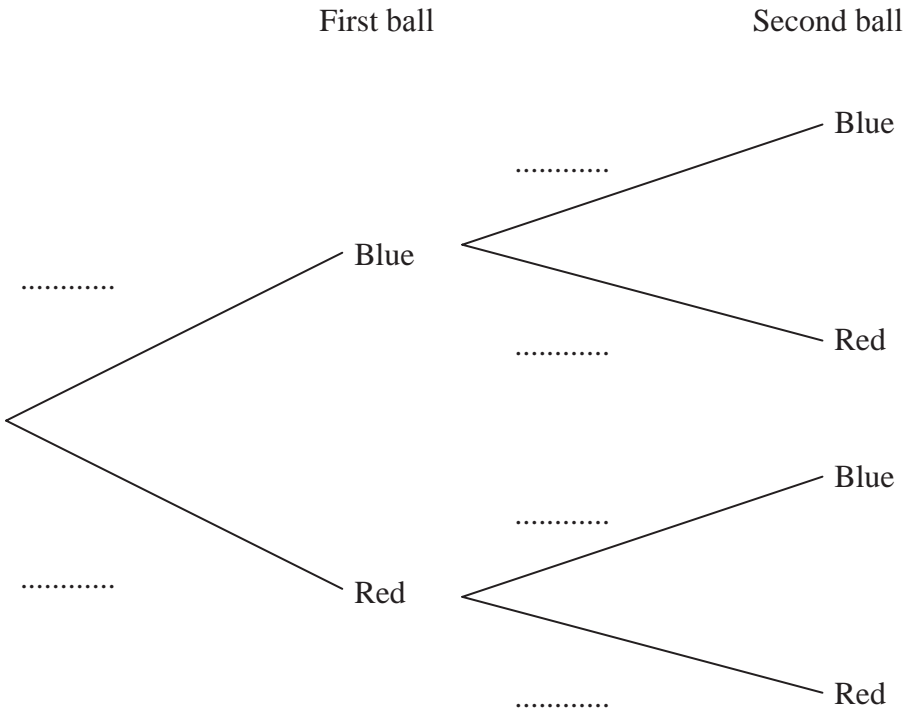

Complete the probability tree diagram.

(2)

(b) Work out the probability that Tara takes exactly one ball of each colour from the box.

.....
(3)

(Total 5 marks)

Lots more free papers at www.bland.in

4. In a game of chess, a player can either win, draw or lose.

The probability that Sophie wins any game of chess is 0.5

The probability that Sophie draws any game of chess is 0.2

Sophie plays 2 games of chess.

(a)

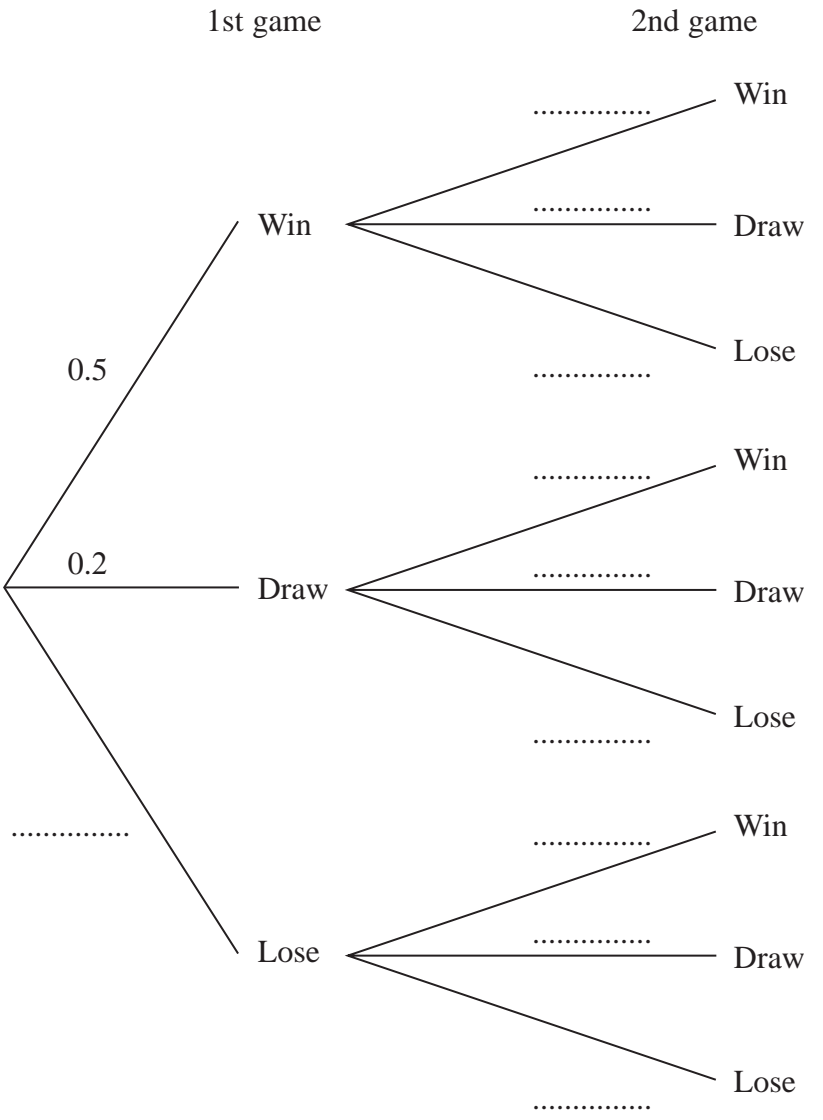

Complete the probability tree diagram.

(2)

(b) Work out the probability that Sophie will win both games.

.....

(2)

(Total 4 marks)

Lots more free papers at www.bland.in

5. Louis puts 3 red balls and 4 blue balls in a bag.
He takes at random a ball from the bag.
He writes down the colour of the ball.
He puts the ball in the bag again.
He then takes at random a second ball from the bag.

(a)

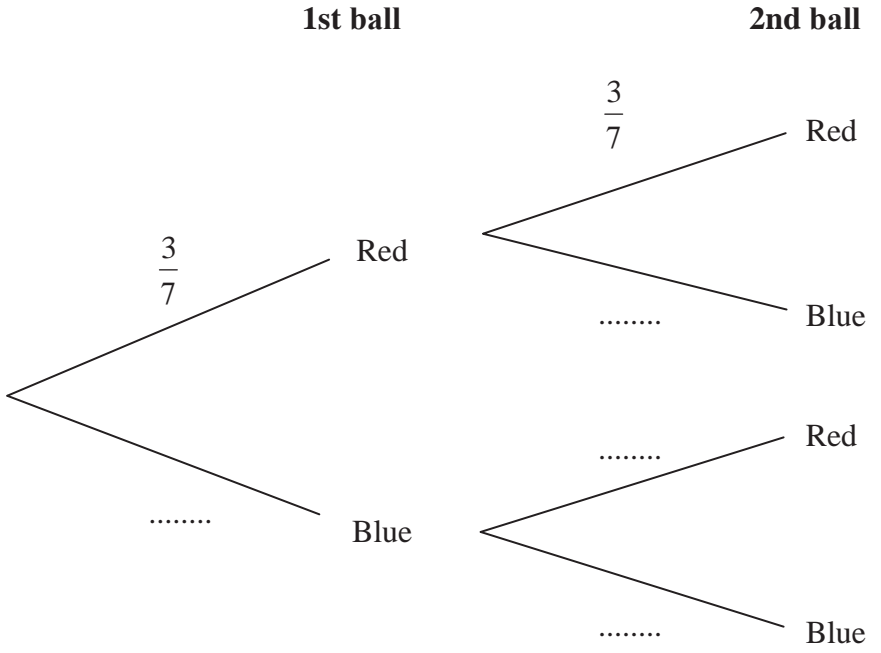

Complete the probability tree diagram.

(2)

(b) Work out the probability that Louis takes two red balls.

.....

(2)

(Total 4 marks)

Lots more free papers at www.bland.in

6. Helen and Anthony each take a medical.

The probability that Helen will pass the medical is 0.9 The probability that Anthony will pass the medical is 0.7

(a)

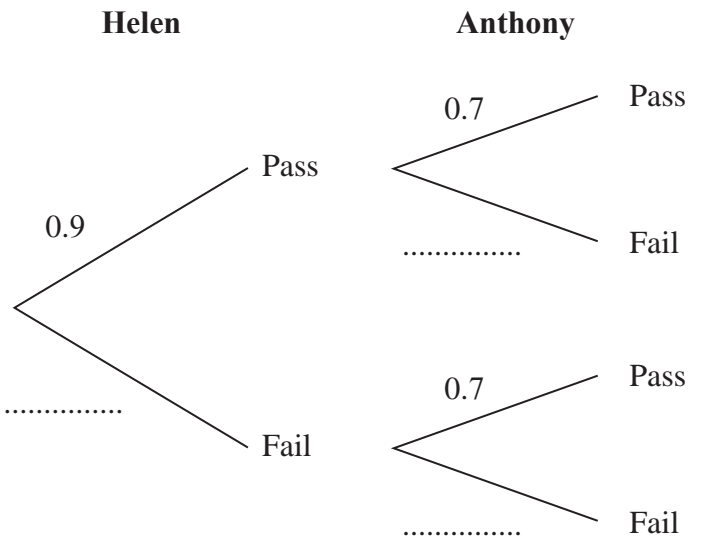

Complete the probability tree diagram.

(2)

(b) Work out the probability that both Helen and Anthony will pass the medical.

.....

(2)

(c) Work out the probability that only one of them will pass the medical.

.....

(3)

(Total 7 marks)

Lots more free papers at www.bland.in

7. There are 3 red sweets, 2 purple sweets and 5 orange sweets in a bag.

Georgina takes a sweet at random.
She eats the sweet.
She then takes another sweet at random.

Work out the probability that both the sweets are the same colour.

.....

(Total 4 marks)

Lots more free papers at www.bland.in

8. Sheila is going to play one game of darts and one game of dominoes.

The probability that she will win the game of darts is $\frac{3}{4}$

The probability that she will win the game of dominoes $\frac{1}{3}$

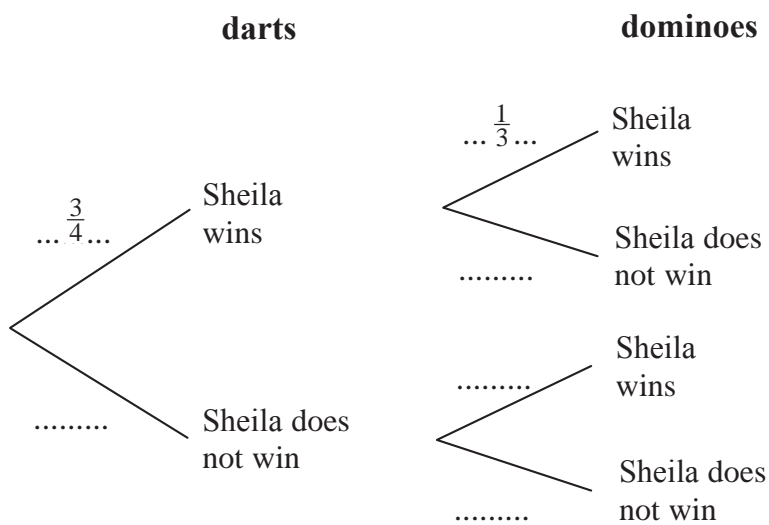

is (a) Complete the probability tree diagram.

(2)

(b) Work out the probability that Sheila will win **exactly** one game.

.....

(3)

Sheila played one game of darts and one game of dominoes on a number of Fridays.
She won at **both** darts and dominoes on 21 Fridays.

(c) Work out an estimate for the number of Fridays on which Sheila did not win either game.

.....

(3)

(Total 8 marks)

Lots more free papers at www.bland.in

9. Ron plays one game of golf and one game of pool.

The probability that Ron will win at golf is $\frac{3}{4}$ The probability that Ron will win at pool is $\frac{1}{3}$

(a)

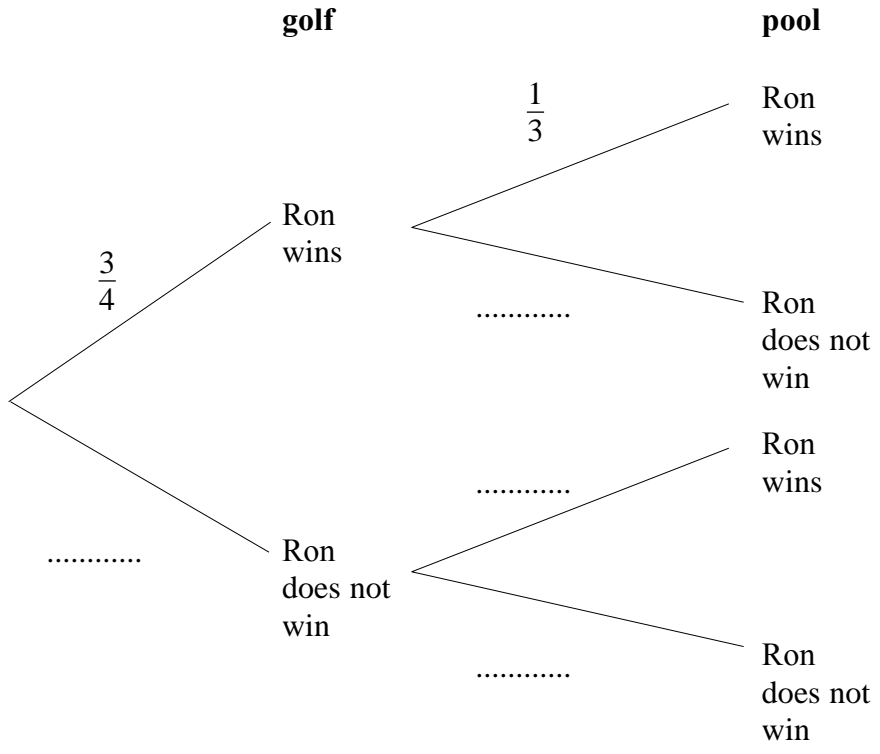

Complete the probability tree diagram below.

(2)

(b) Work out the probability that Ron wins both games.

.....
(2)

(c) Work out the probability that Ron will win only one game.

.....
(3)

(Total 7 marks)

Lots more free papers at www.bland.in