Ma

KEY STAGE 3

TIER 3–5

2008

Mathematics test

Paper 2

Calculator allowed

First name _____

Last name _____

School _____

Remember

- The test is 1 hour long.
- You may use a calculator for any question in this test.
- You will need: pen, pencil, rubber, ruler, tracing paper (optional) and a calculator.
- This test starts with easier questions.
- Try to answer all the questions.
- Write all your answers and working on the test paper – do not use any rough paper. Marks may be awarded for working.
- Check your work carefully.
- Ask your teacher if you are not sure what to do.

For marker's use only

TOTAL MARKS	

Sourced from SATs-Papers.co.uk

http://www.SATs-Papers.co.uk

Instructions

Answers

This means write down your answer or show your working and write down your answer.

Calculators

You **may** use a calculator to answer any question in this test.

Sourced from SATs-Papers.co.uk http://www.SATs-Papers.co.uk

1. (a) Draw lines to show **all** the numbers rounded to the nearest hundred.

The first one is done for you.

Number	**Nearest hundred**
912	800
990	900
955	1000
849	
881	

2 marks

(b) A number rounded to the **nearest ten** is **50**

Give an example of what the number could be.

_____

1 mark

Give a **different** example of what the number could be.

_____

1 mark

Sourced from SATs-Papers.co.uk http://www.SATs-Papers.co.uk

2.

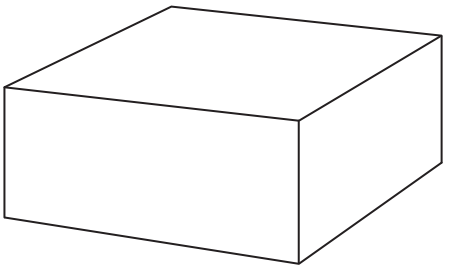

Look at this drawing of a cuboid.

(a) How many **rectangular faces** does the cuboid have?

_____ 1 mark

(b)

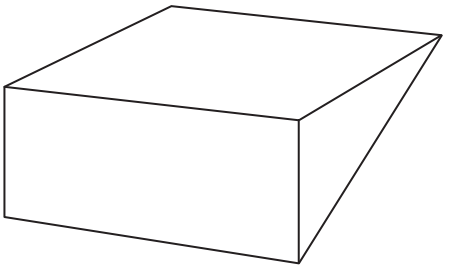

The cuboid is cut in half through its corners.

Here is the shape of one half.

How many **triangular faces** does this shape have?

_____ 1 mark

How many **rectangular faces** does this shape have?

_____ 1 mark

Sourced from SATs-Papers.co.uk http://www.SATs-Papers.co.uk

3. Here are three different number lines.

Show the position of **40** by drawing an arrow (↓) on each one.

The first one is done for you.

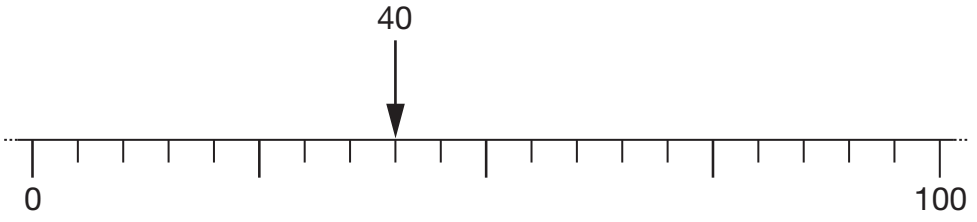

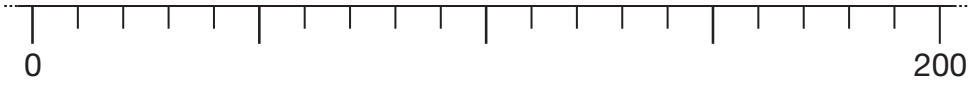

1 mark

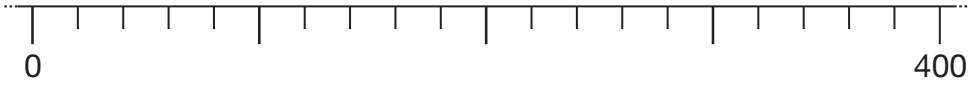

1 mark

Sourced from SATs-Papers.co.uk http://www.SATs-Papers.co.uk

4.

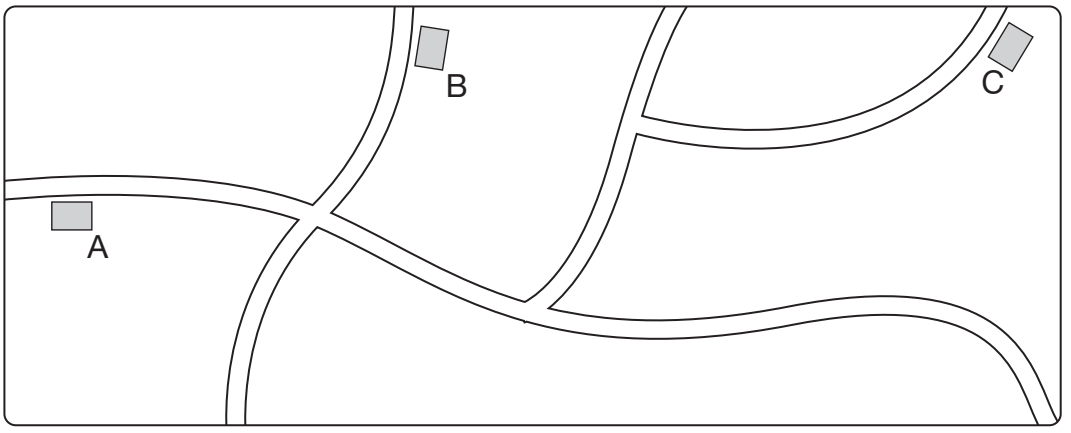

Look at the map.

Here are the directions to get from **house A to house B**.

> Come out of house A and turn right.
>
> Then take the first road on the left.
>
> Then house B is on the right.

(a) Complete the directions to get back from **house B to house A**.

> Come out of house B and turn *left*
>
> Then take the first road on the _____
>
> Then house A is on the _____

1 mark

(b) Andrew wants to know how to get from **house A to house C**.

Write directions for Andrew below.

_____

_____

_____

_____

2 marks

Sourced from SATs-Papers.co.uk http://www.SATs-Papers.co.uk

5. Write the missing numbers on these cheques.

The first one is done for you.

Pay *J. Baker* — *Date: 30.04.08*

Thirty-eight pounds and — £ 38 . 67

sixty-seven pence

H. Norris

Pay *T. Jones* — *Date: 30.04.08*

One hundred and two pounds and — £

seventy pence

H. Norris

1 mark

Pay *B. Torres* — *Date: 30.04.08*

One hundred and twenty pounds and — £

seven pence

H. Norris

1 mark

Sourced from SATs-Papers.co.uk http://www.SATs-Papers.co.uk

6. The table shows the opening times for a theme park.

	April 1st to October 31st	November 1st to March 31st
Monday to Friday	11am to 7pm	Closed
Saturday and Sunday	10am to 8pm	11am to 4pm

(a) At what time does the theme park close on Saturdays in August?

_____ pm

1 mark

(b) For how many months is the theme park open 7 days a week?

_____ months

1 mark

(c) On a Saturday in January, Mina arrives at the theme park at 11am.

She stays until closing time.

How long does she stay at the theme park?

_____ hours

1 mark

Sourced from SATs-Papers.co.uk http://www.SATs-Papers.co.uk

7. James says:

> Adding two odd numbers always gives an odd number answer.

Give an example to show that James is **wrong**.

1 mark

8. (a) What number is 378 **more than** 1756?

1 mark

(b) What number is 378 **times as big as** 1756?

1 mark

Sourced from SATs-Papers.co.uk http://www.SATs-Papers.co.uk

9.

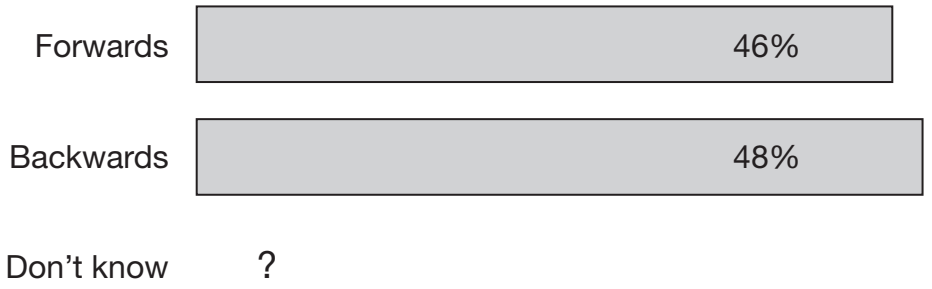

Here is a question from a survey.

> In a time machine, would you like to go forwards or backwards in time?

People said ‘Forwards’, ‘Backwards’ or ‘Don’t know’.

Results:

The bar for ‘Don’t know’ has not been drawn.

What percentage of people said ‘Don’t know’?

_____ %

2 marks

Sourced from SATs-Papers.co.uk http://www.SATs-Papers.co.uk

10.

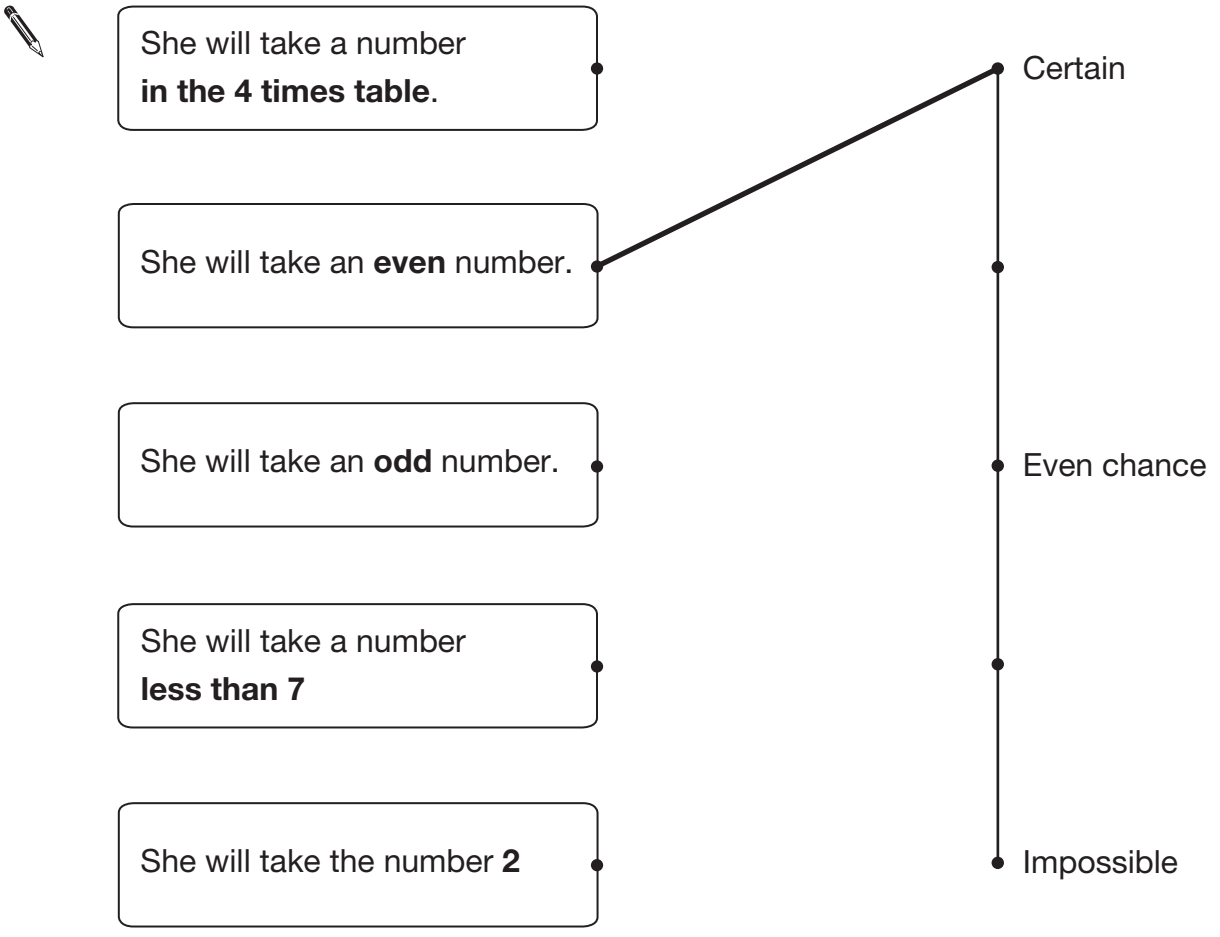

A pupil has these four number cards.

2	4	6	8

She is going to mix them up and take one card at random.

Match each statement to the correct position on the probability scale.

One is done for you.

2 marks

Sourced from SATs-Papers.co.uk http://www.SATs-Papers.co.uk

11. Some people use this rule to work out how many hours' sleep each night young children need.

> **Subtract** the child's age in years **from 30**,
> then **divide** the result by **2**

(a) Sanjay is **8** years old.

Use the rule to work out how many hours' sleep he needs.

_____ hours

1 mark

(b) Lisa is **6** years old.

She wakes up every morning at **7 am**.

Use the rule to work out what time she needs to go to sleep.

_____

2 marks

Sourced from SATs-Papers.co.uk http://www.SATs-Papers.co.uk

12.

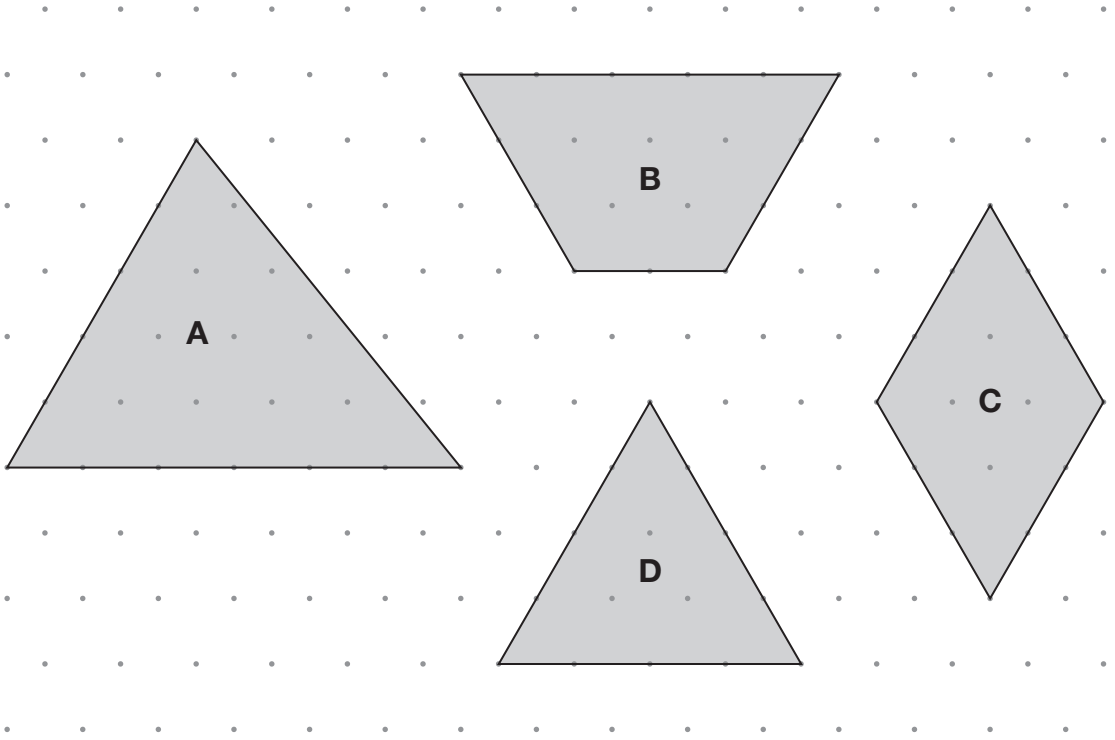

Look at the shaded shapes drawn on an isometric grid.

Write each of B, C and D in its correct place in the table below.

	No equal sides	Exactly 2 equal sides	More than 2 equal sides
Has 3 sides	A		
Has more than 3 sides			

2 marks

Sourced from SATs-Papers.co.uk http://www.SATs-Papers.co.uk

13. Some people in a supermarket are shopping for food.

(a) **100g** of cheese costs **46p**.

Peter buys **250g** of the cheese.

How much does he pay?

£

1 mark

(b) Tins of beans cost **36p each**.

What is the largest number of these tins John can buy with **£2**?

1 mark

Sourced from SATs-Papers.co.uk http://www.SATs-Papers.co.uk

14.

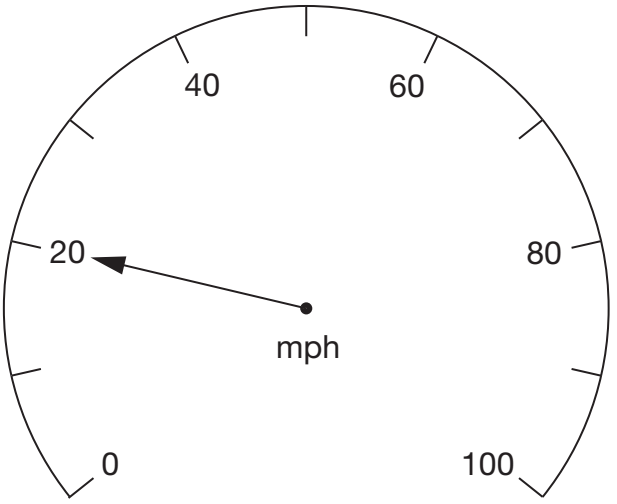

The arrow on this dial shows a speed of **20 mph**.

(a)

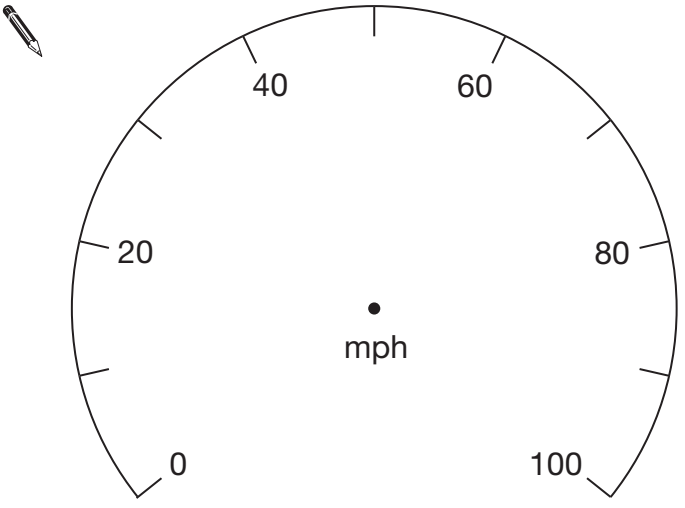

Draw an arrow on the dial below to show a speed of **65 mph**.

1 mark

(b) **160 km/h** is about the same as **100 mph**.

What speed in **km/h** is about the same as **25 mph**?

_____ km/h

1 mark

Sourced from SATs-Papers.co.uk http://www.SATs-Papers.co.uk

15.

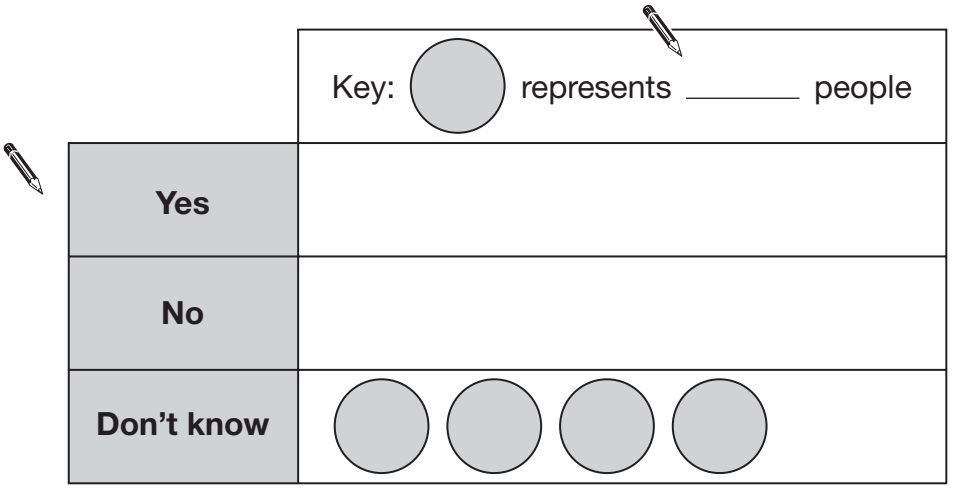

Sam asked pupils in his class:

Do you like American football?

There were **30** pupils in his class.

The same number of pupils said ‘Yes’ as said ‘No’.

12 pupils said ‘Don’t know’.

Complete the key and the rows for Yes and No in Sam’s pictogram.

_____

_____
2 marks

Sourced from SATs-Papers.co.uk http://www.SATs-Papers.co.uk

16.

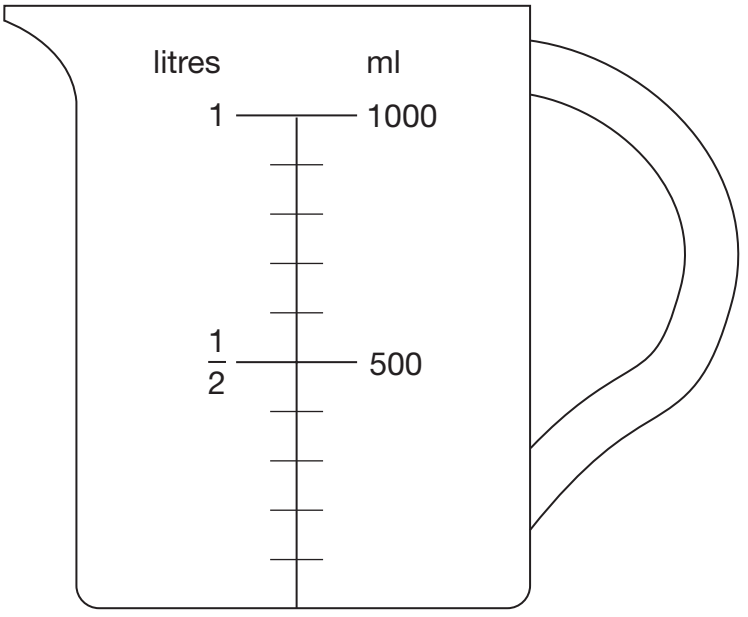

A jug measures in litres and in millilitres.

You can use the diagram to help you write the missing values below.

The first one is done for you.

$\frac{1}{2}$ litre = *500* ml

$\frac{3}{4}$ litre = _____ ml

1 mark

$\frac{1}{10}$ litre = _____ ml

1 mark

_____ litre = 200 ml

1 mark

Sourced from SATs-Papers.co.uk http://www.SATs-Papers.co.uk

17.

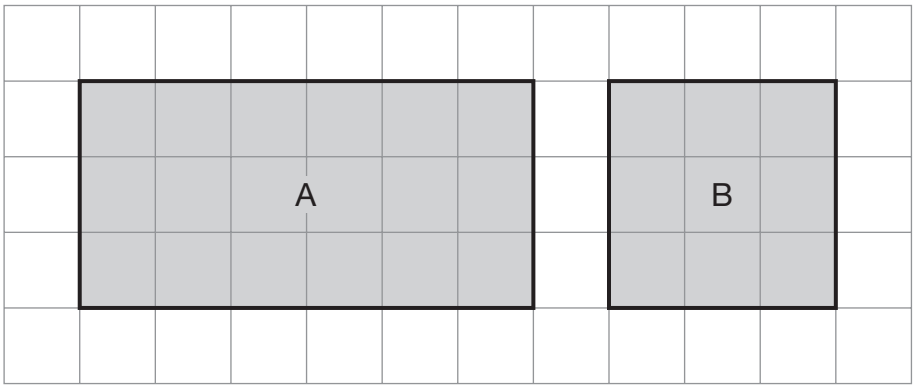

Look at the shaded shapes drawn on a square grid.

(a) Nick says:

> The **area** of rectangle A is **double** the area of square B.

Is he correct?

☐ Yes ☐ No

Explain your answer.

1 mark

(b) Alice says:

> The **perimeter** of rectangle A is **double** the perimeter of square B.

Is she correct?

☐ Yes ☐ No

Explain your answer.

1 mark

Sourced from SATs-Papers.co.uk http://www.SATs-Papers.co.uk

18.

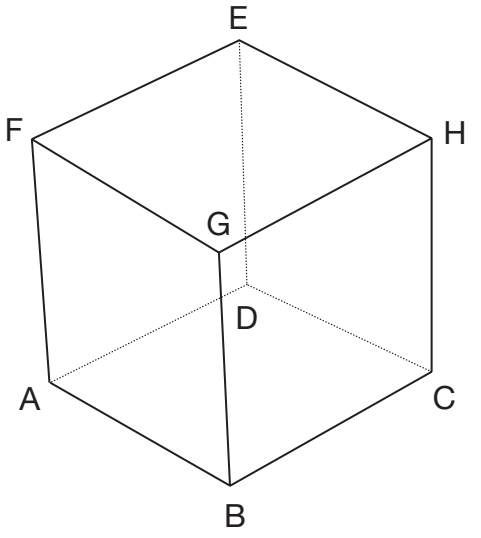

Look at the diagram of Megan's cube.

Megan puts her finger on point A.

She can move her finger along **3 edges** to get from point **A** to point **H** without taking it off the cube.

Complete the table below to show **all 6 ways** she can do this.

One way is done for you.

Ways of moving from A to H
A → B → C → H

2 marks

Sourced from SATs-Papers.co.uk http://www.SATs-Papers.co.uk

19.

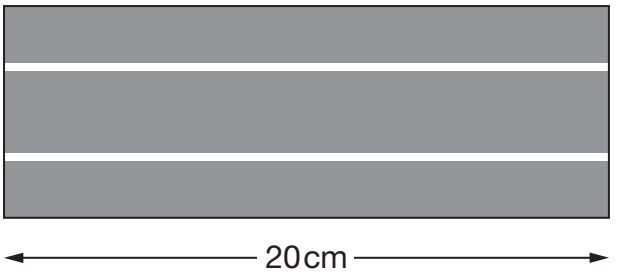

(a) A straight piece of model car track is 20 cm in length.

How many of these straight pieces are needed to make a **1 metre** track?

_____

1 mark

(b)

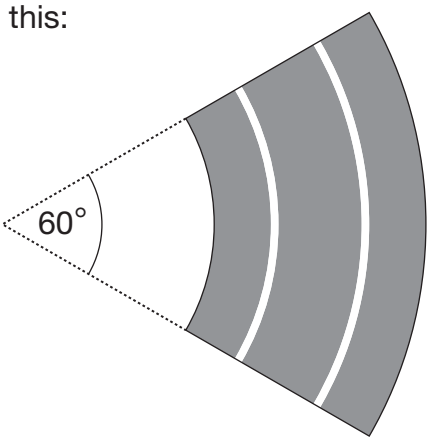

A curved piece of track looks like this:

How many of these curved pieces are needed to make a **complete circle** of track?

_____

1 mark

Sourced from SATs-Papers.co.uk http://www.SATs-Papers.co.uk

20. Match each statement to the correct expression.

The first one is done for you.

Add 2 to a	2
Subtract 2 from a	$2 - a$
Multiply a by **2**	$a + 2$
Divide a by **2**	$2a$
Multiply a by **itself**	$a - 2$
	$\frac{2}{a}$
	a^2
	$\frac{a}{2}$

2 marks

Sourced from SATs-Papers.co.uk http://www.SATs-Papers.co.uk

21.

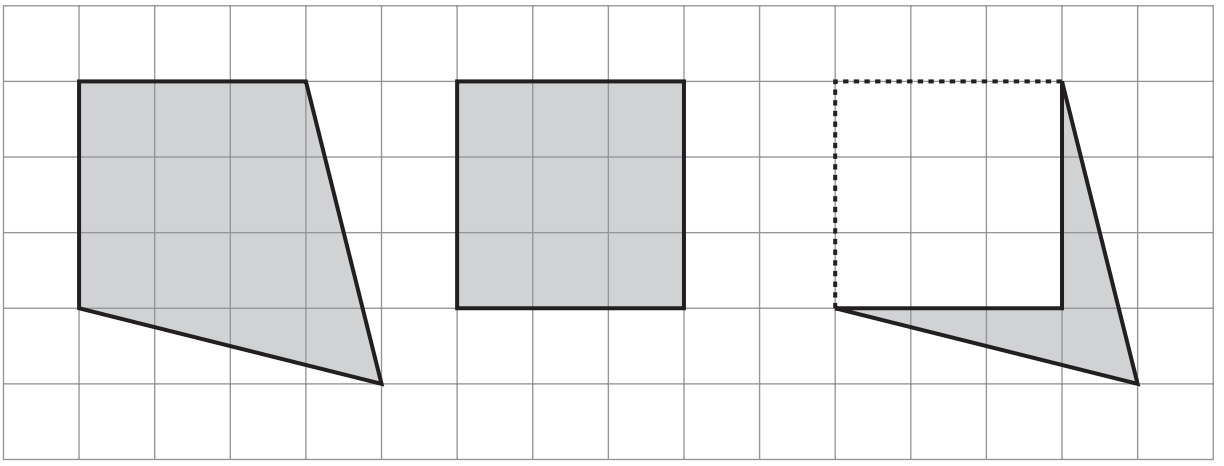

Look at the shapes drawn on the centimetre square grid.

For each one, work out the **area** that is **shaded**.

The first one is done for you.

Area = 12 cm^2 Area = _____ cm^2 Area = _____ cm^2

1 mark

22. (a) Look at the equation.

$$n + 3 = 12$$

Use it to work out the value of $n - 3$

_____

1 mark

(b) Now look at this equation.

$$n + 3 = 7$$

Use it to work out the value of $n - 6$

_____

1 mark

Sourced from SATs-Papers.co.uk http://www.SATs-Papers.co.uk

23.

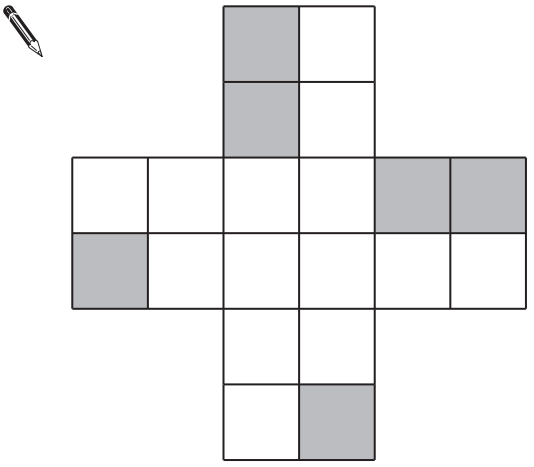

(a) Shade **two** more squares on the shape below so that it has **rotation symmetry** of order **4**

1 mark

(b)

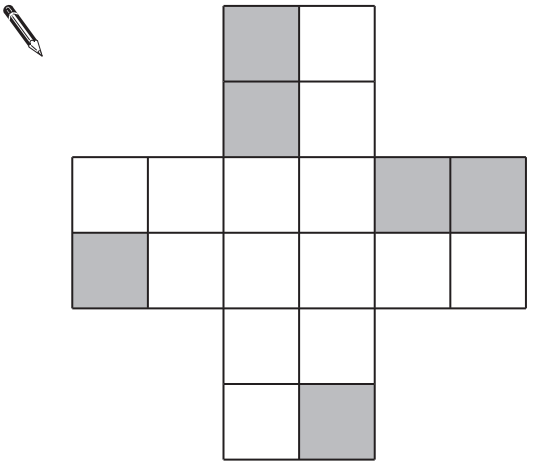

Now shade **four** more squares on the shape below so that it has **rotation symmetry** of order **2**

1 mark

Sourced from SATs-Papers.co.uk http://www.SATs-Papers.co.uk

24. Kim works in a shop.

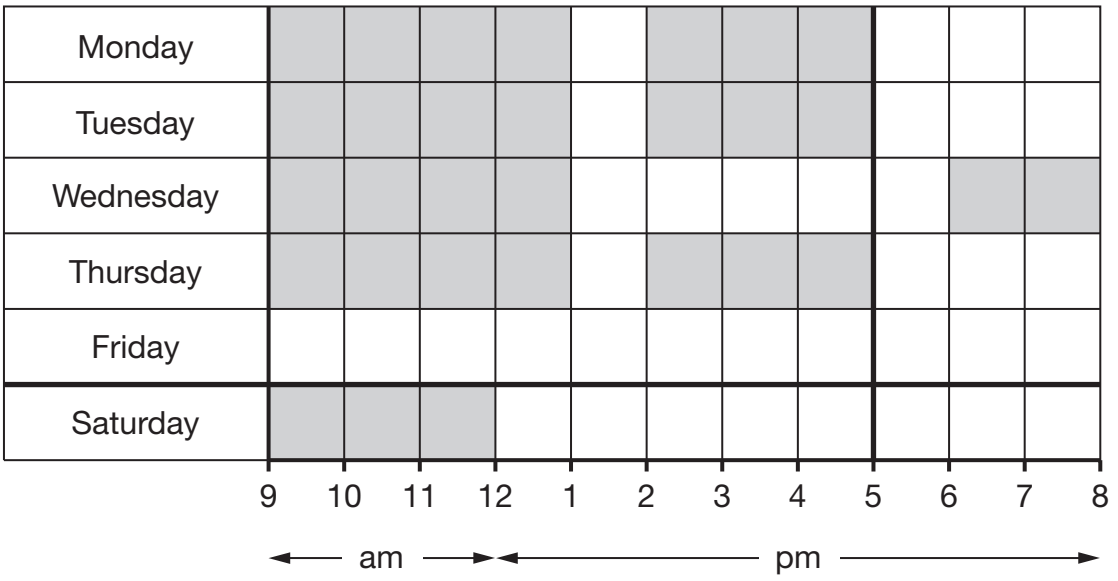

The shaded squares on the diagram below show the hours she worked in one week.

The table shows her pay for each hour worked.

	Pay for each hour worked
Monday to Friday, 9am to 5pm	£6.35
Monday to Friday, after 5pm	£7.50
Saturday	£7.50

Sourced from SATs-Papers.co.uk http://www.SATs-Papers.co.uk

How much was Kim's pay for this week?

£

2 marks

25. Here is some information about three people.

- Jo is 2 years older than Harry.
- Kate is twice as old as Jo.

Write an expression for each person's age using n

The first one is given.

Harry's age n

Jo's age _____

1 mark

Kate's age _____

1 mark

Sourced from SATs-Papers.co.uk http://www.SATs-Papers.co.uk

26. A famous mathematician claimed that:

> Every **even** number greater than 4 can be written as the **sum of a pair of prime** numbers.

For example: 8 can be written as the sum of 3 and 5, and 3 and 5 are both prime numbers.

(a) Write a pair of **prime** numbers that **sum to 16**

_____ and _____ _____
1 mark

Now write a **different** pair of prime numbers that sum to 16

_____ and _____ _____
1 mark

(b) Now choose an **even** number that is **greater than 16**, then write a pair of **prime** numbers that sum to your even number.

Complete the sentence below.

The even number _____ can be written as

the sum of the prime numbers _____ and _____ _____
1 mark

Sourced from SATs-Papers.co.uk http://www.SATs-Papers.co.uk

27.

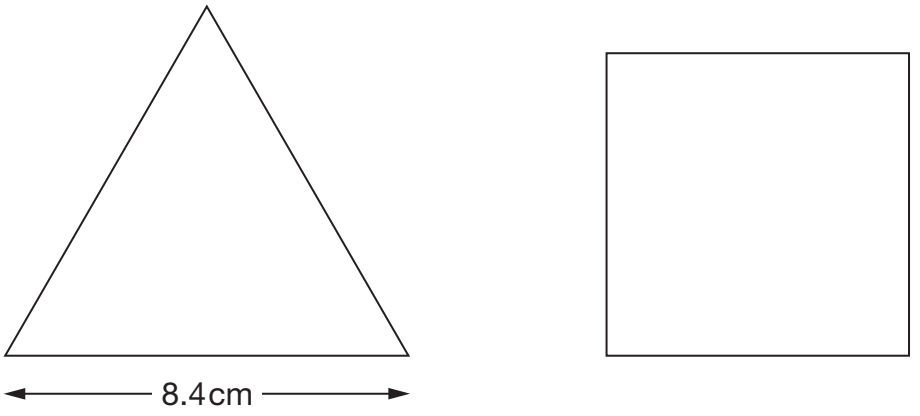

The diagrams show an **equilateral triangle** and a **square**.

The shapes are not drawn accurately.

The side length of the equilateral triangle is 8.4cm.

The **perimeter** of the square is the **same** as the perimeter of the equilateral triangle.

Work out the **side length** of the square.

cm

2 marks

Sourced from SATs-Papers.co.uk http://www.SATs-Papers.co.uk

END OF TEST

© Qualifications and Curriculum Authority 2008

QCA/08/3288 (Pupil pack)
QCA/08/3286 (Mark scheme pack) 282668

Sourced from SATs-Papers.co.uk
http://www.SATs-Papers.co.uk